Dividing into equal groups

Grade 3 Division Worksheet

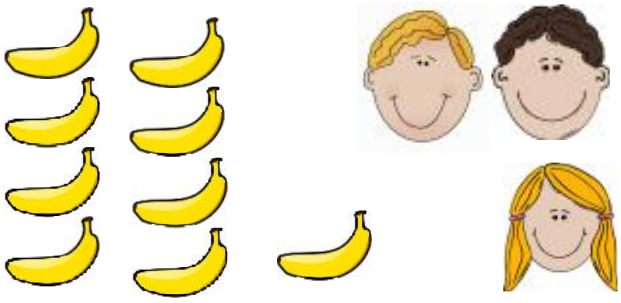

Divide the food between the kids & write the division equation.

____ ÷ ____ = ____

How many bananas does each kid get? ____

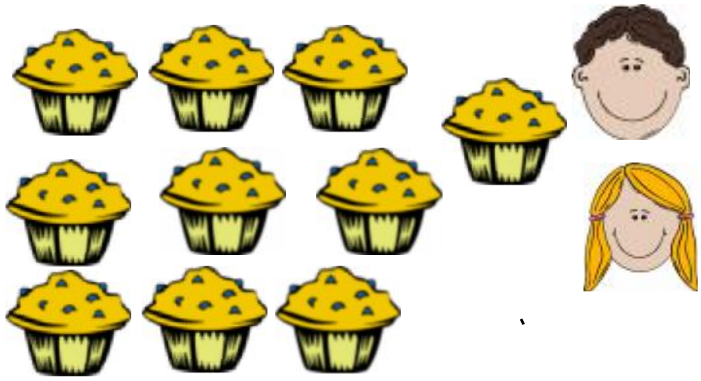

____ ÷ ____ = ____

How many muffins does each kid get? ____

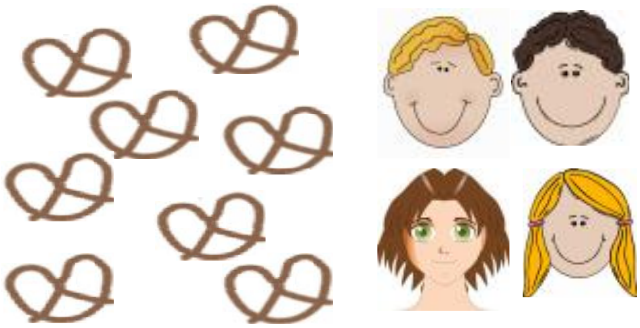

____ ÷ ____ = ____

How many pretzels does each kid get? ____

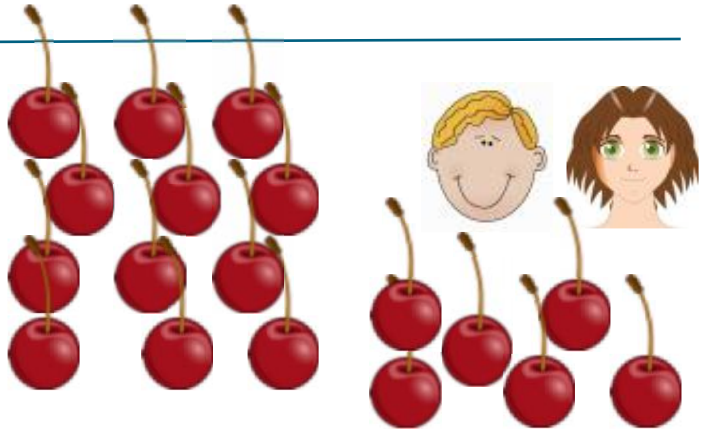

____ ÷ ____ = ____

How many cherries does each kid get? ____

© www.k5learning.com

Dividing into equal groups

Grade 3 Division Worksheet

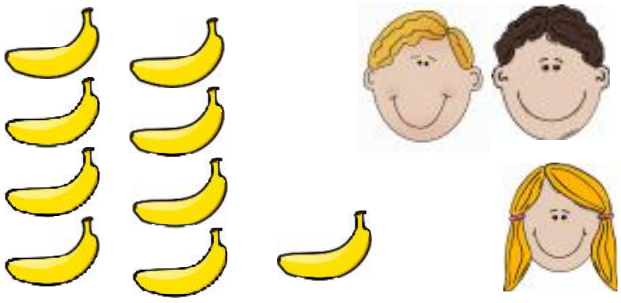

Divide the food between the kids & write the division equation.

$9 \div 3 = 3$

How many bananas does each kid get? **3**

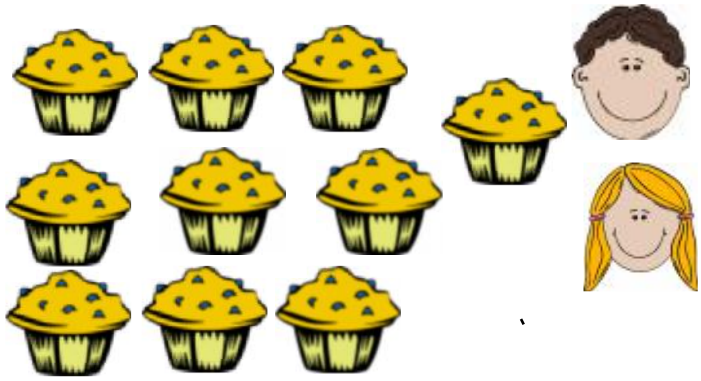

$10 \div 2 = 5$

How many muffins does each kid get? **5**

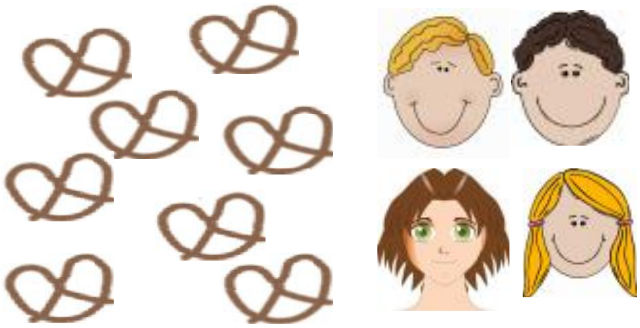

$8 \div 4 = 2$

How many pretzels does each kid get? **2**

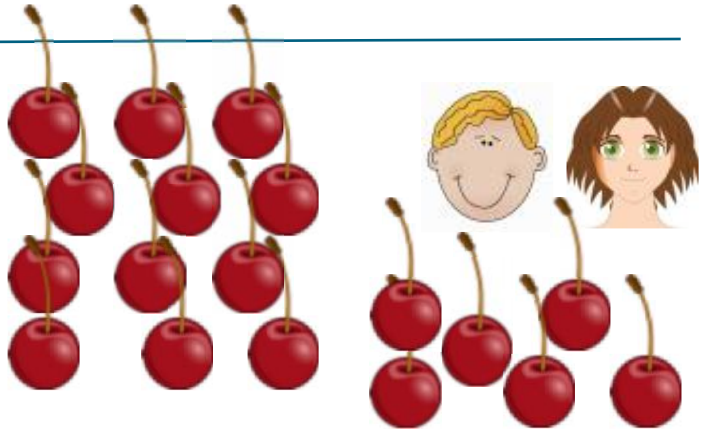

$18 \div 2 = 9$

How many cherries does each kid get? **9**

© www.k5learning.com